Linear Graph Sketching – Fill in the blanks!

ACCESS MATHS

Equation	Y-intercept	Gradient	Equation of a parallel line	X-Intercept	Perpendicular gradient	Sketch
$y = 4x - 1$						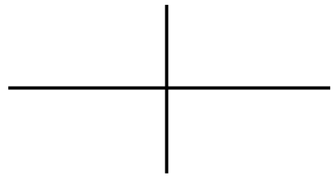
$y = 6x - 3$						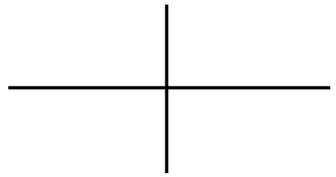
$y = 3x + 6$						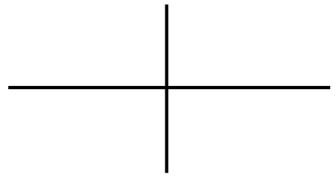
	4		$y = 2x + 5$			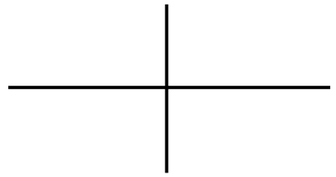
	-1		$3y = 12x - 5$			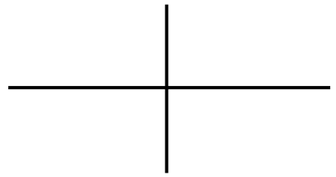
					$-\frac{1}{2}$	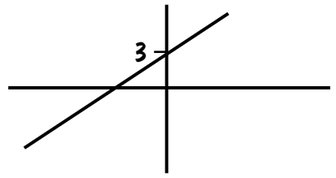
	-8				4	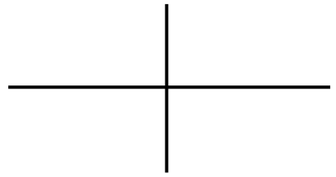