Starting Six

ACCESS MATHS

List the first 5 square numbers

List the first 5 multiples of 6

I biased coin is flipped, the probability of heads is 0.3

What is the probability it lands on a tail?

Complete the probability tree

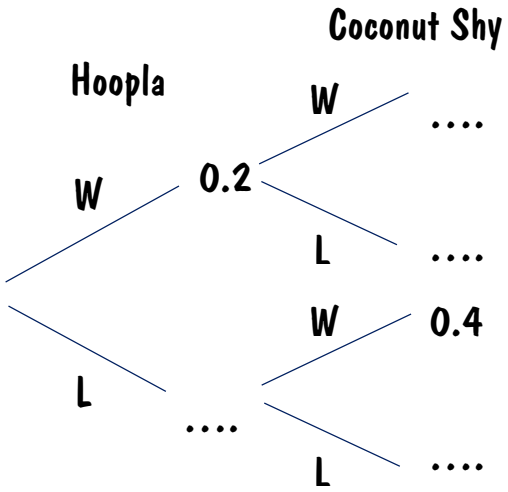

Complete the Venn Diagram

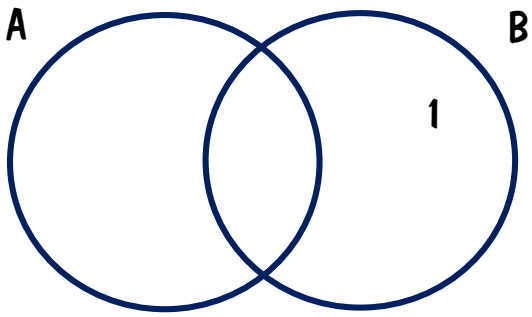

Set A: First 6 prime numbers
Set B: Factors of 36

In bag A there are 3 red and 4 blue counters.
In bag B there are 2 red and 7 blue counters.

What is the probability that I take a red counter from both bags at random?

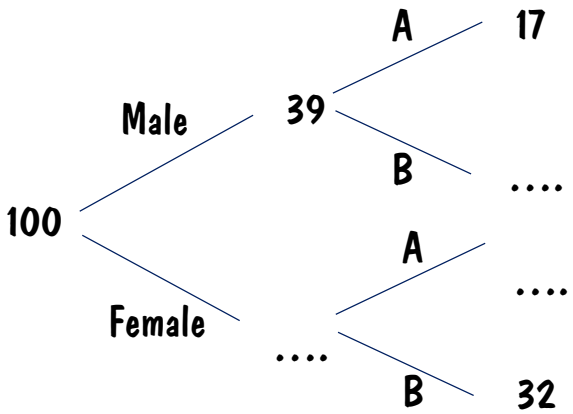

Complete the frequency tree

What is the probability a female chose option A?

Score ____ / 6

Starting Six

ACCESS MATHS

List the first 5 square numbers

List the first 5 multiples of 6

I biased coin is flipped, the probability of heads is 0.3

What is the probability it lands on a tail?

Complete the probability tree

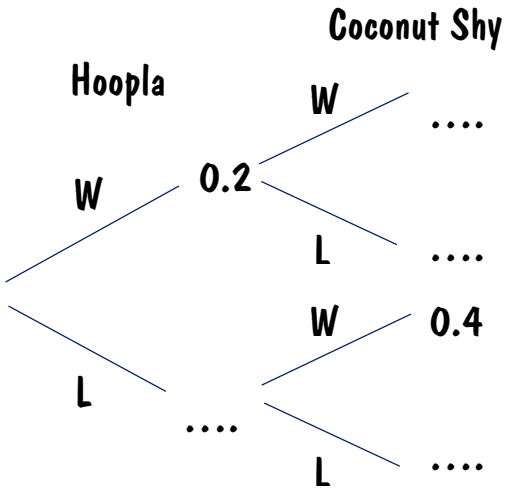

Complete the Venn Diagram

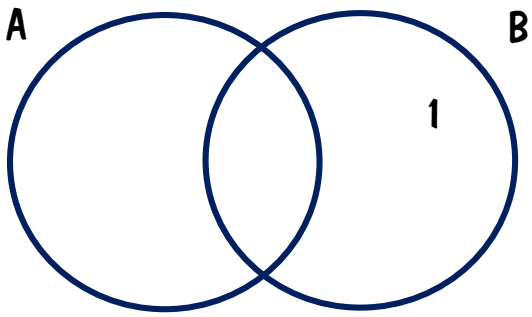

Set A: First 6 prime numbers
Set B: Factors of 36

In bag A there are 3 red and 4 blue counters.
In bag B there are 2 red and 7 blue counters.

What is the probability that I take a red counter from both bags at random?

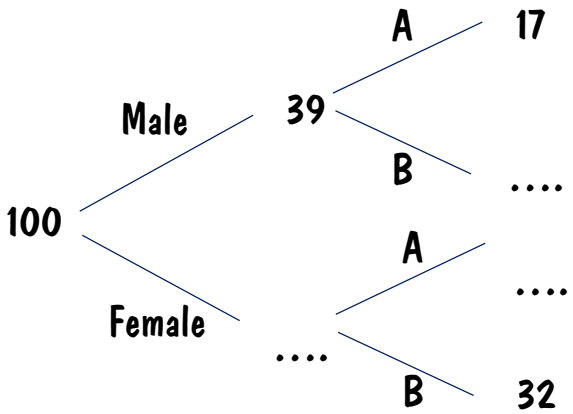

Complete the frequency tree

What is the probability a female chose option A?

Score ____ / 6