Functional Area Problems (1)

ACCESS MATHS

Each structure needs to be covered in paint or varnish, the cost of a tin of either is given in each question. Work out the total cost of covering each structure completely.

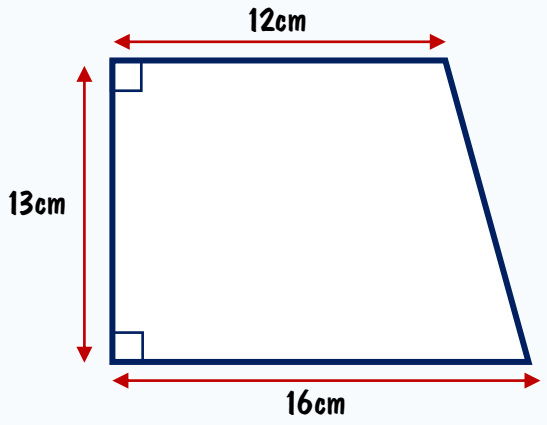

A tin of paint covers $40cm^2$ and costs £3.99

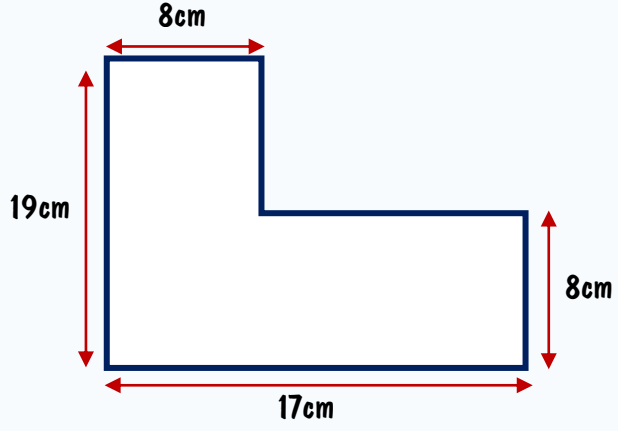

A tin of varnish covers $0.8m^2$ and costs £4.99

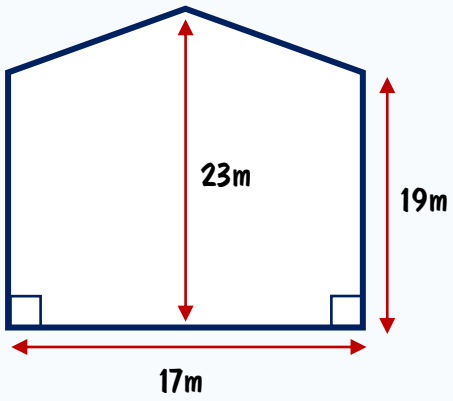

A tin of paint covers $90cm^2$ and costs £2.49

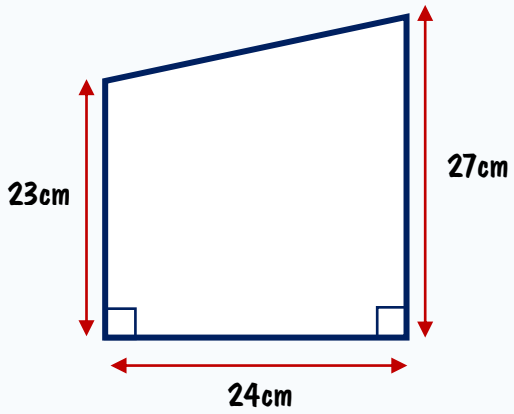

A tin of paint covers $1.2m^2$ and costs £4.49

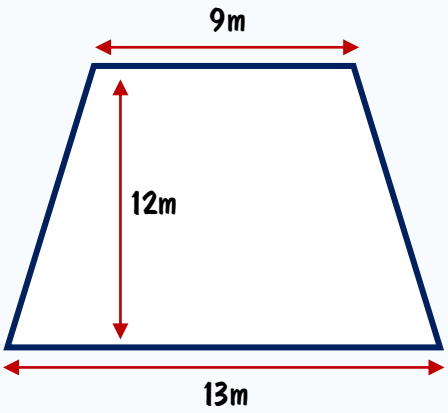

A tin of paint covers $20cm^2$ and costs 97p

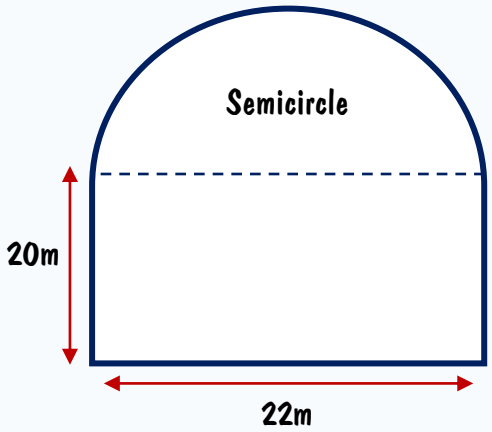

A tin of varnish covers $40m^2$ and costs £22.49

Extension

In each question it is found that a tin covers 10% more than expected.
How does this effect the amount of tins needed in each question?

Functional Area Problems (1)

ACCESS MATHS

Each structure needs to be covered in paint or varnish, the cost of a tin of either is given in each question. Work out the total cost of covering each structure completely.

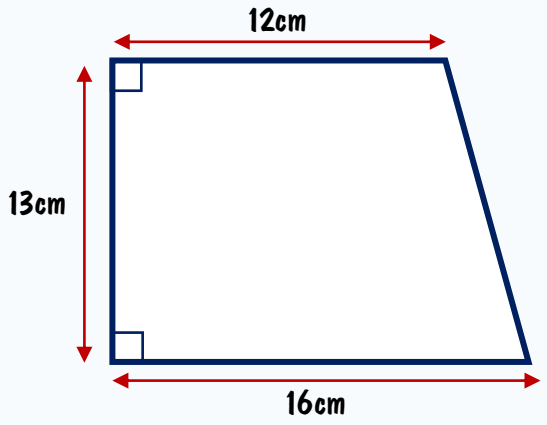

A tin of paint covers $40cm^2$ and costs £3.99

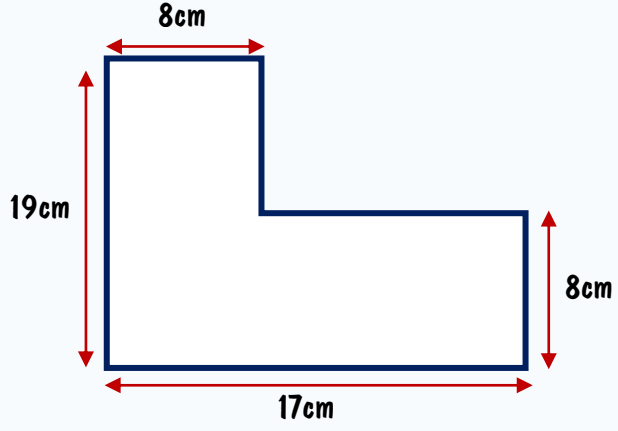

A tin of varnish covers $0.8m^2$ and costs £4.99

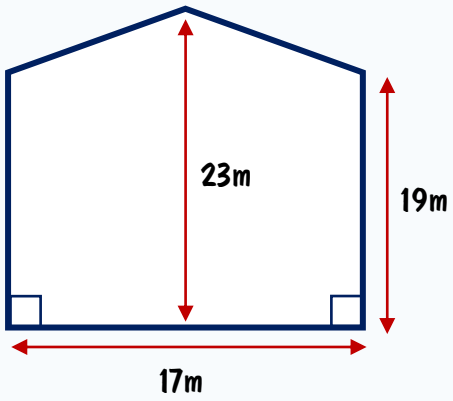

A tin of paint covers $90cm^2$ and costs £2.49

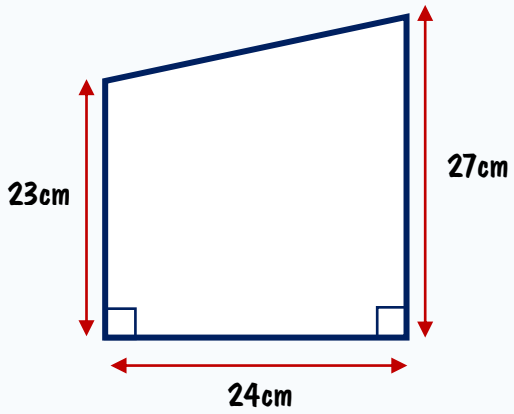

A tin of paint covers $1.2m^2$ and costs £4.49

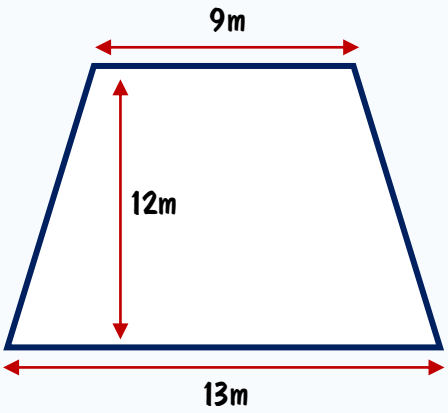

A tin of paint covers $20cm^2$ and costs 97p

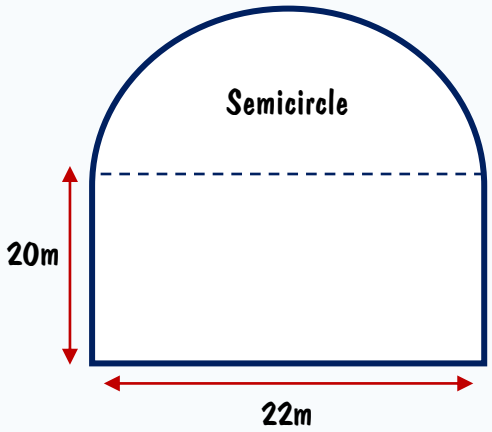

A tin of varnish covers $40m^2$ and costs £22.49

Extension

In each question it is found that a tin covers 10% more than expected.
How does this effect the amount of tins needed in each question?