Parabola Sketching – Fill in the blanks!

ACCESS MATHS

Equation	Y-intercept	Factorisation	Roots	Complete the square	Turning Point	Sketch
$x^2 + 4x + 3$						
$x^2 - 6x - 16$						
$x^2 - 8x + 15$						
		$(x - 4)(x + 2)$				
			$x=3$ $x=7$			
				$(x+1)^2 - 25$		
					$(6,-1)$	